MATIF

MATEMATIK I FOLKESKOLEN

ELEVARK

POST 1

POST 2

POST 3

POST 4

POST 5

POST 6

POST 7

POST 8

POST 9

POST 10

POST 11

POST 12

MATIF

MATEMATIK I FOLKESKOLEN

LÆRERARK

POST 1	Hvor mange rumskibe er der på billedet?	SVAR: 8
POST 2	Hvor mange rumvæsner er der på billedet?	SVAR: 9
POST 3	Hvor mange sure rumvæsner er der på billedet?	SVAR: 6
POST 4	Hvor mange glade rumvæsner er der på billedet?	SVAR: 5
POST 5	Hvor mange lilla rumvæsner er der på billedet?	SVAR: 4
POST 6	Hvor mange planeter er der på billedet?	SVAR: 5
POST 7	Hvor mange grønne rumvæsner er der på billedet?	SVAR: 7
POST 8	Hvor mange rumskibe er der på billedet?	SVAR: 7
POST 9	Hvor mange bange rumvæsner er der på billedet?	SVAR: 3
POST 10	Hvor mange planeter er der på billedet?	SVAR: 6
POST 11	Hvor mange rumvæsner er kede af det på billedet?	SVAR: 4
POST 12	Hvor mange røde rumvæsner er der på billedet?	SVAR: 3

POST 1

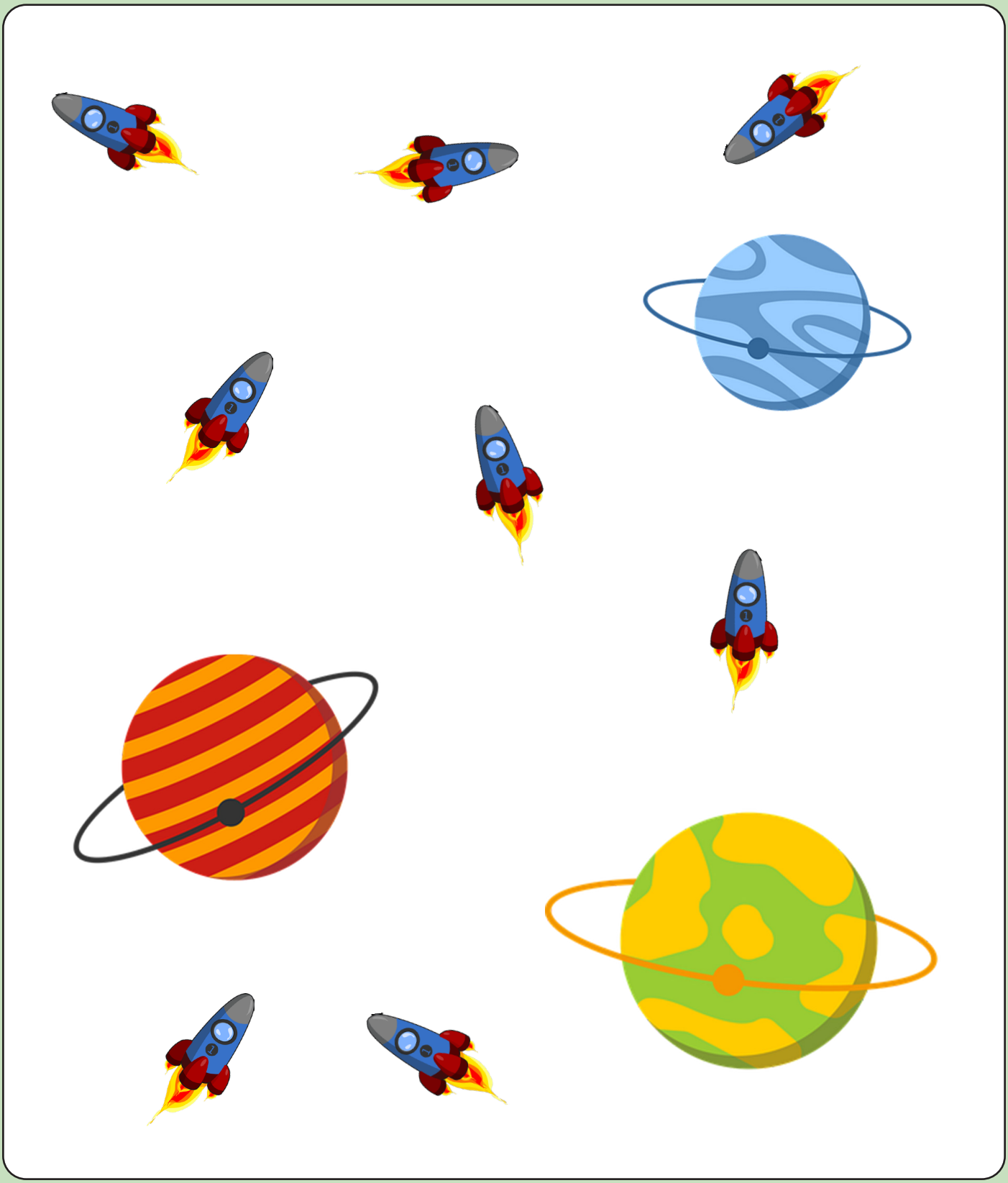

POST 2

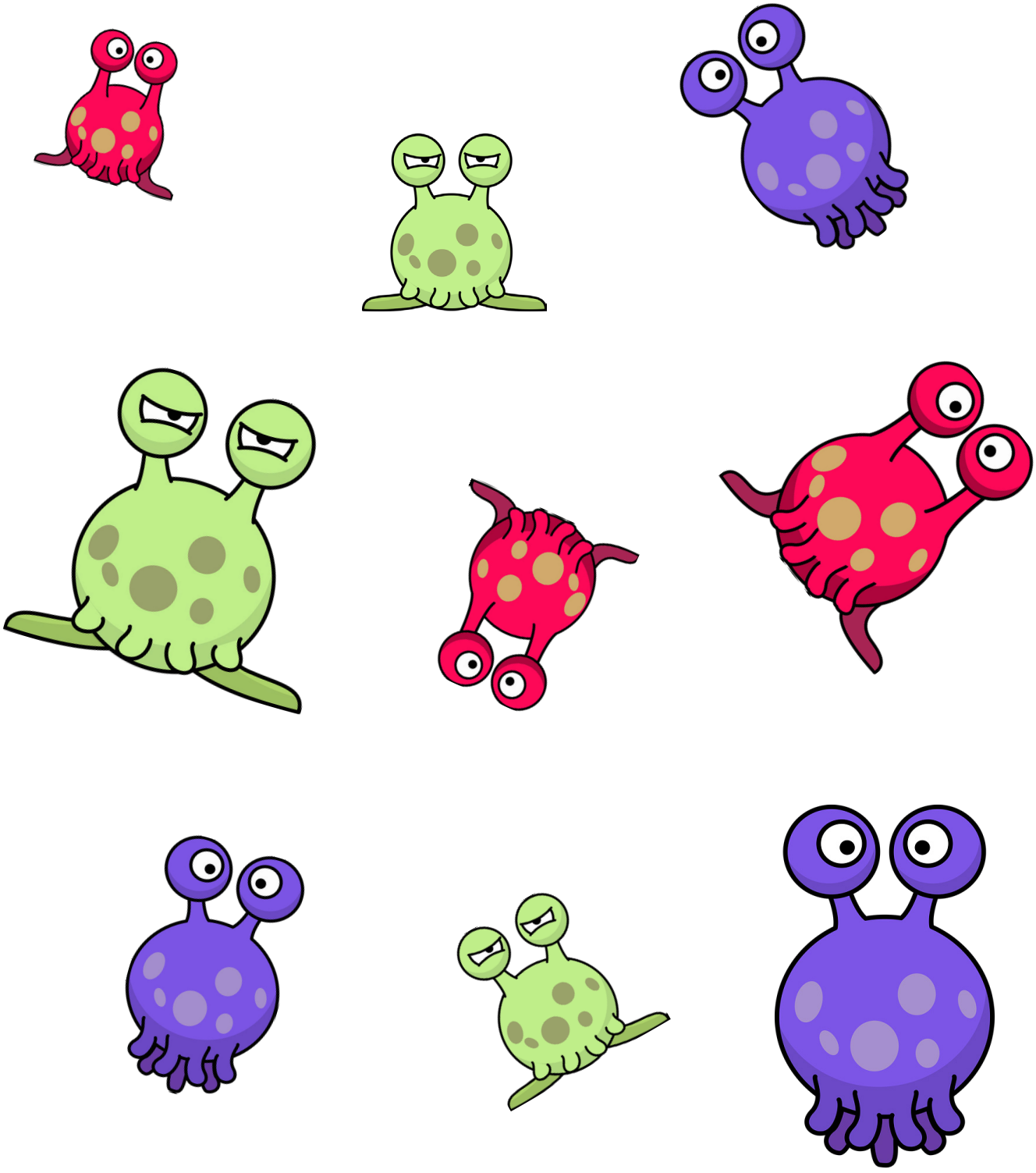

POST 3

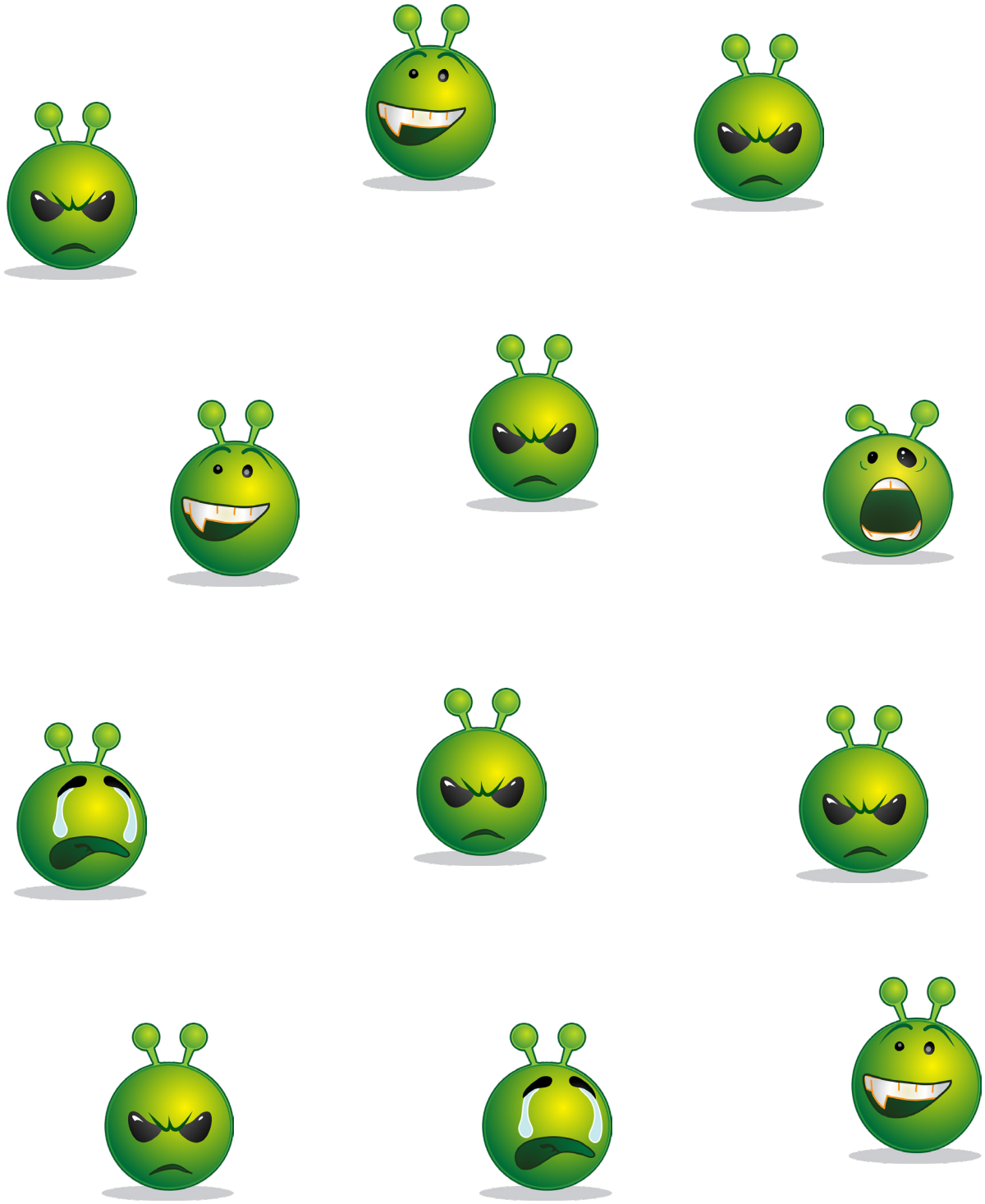

POST 4

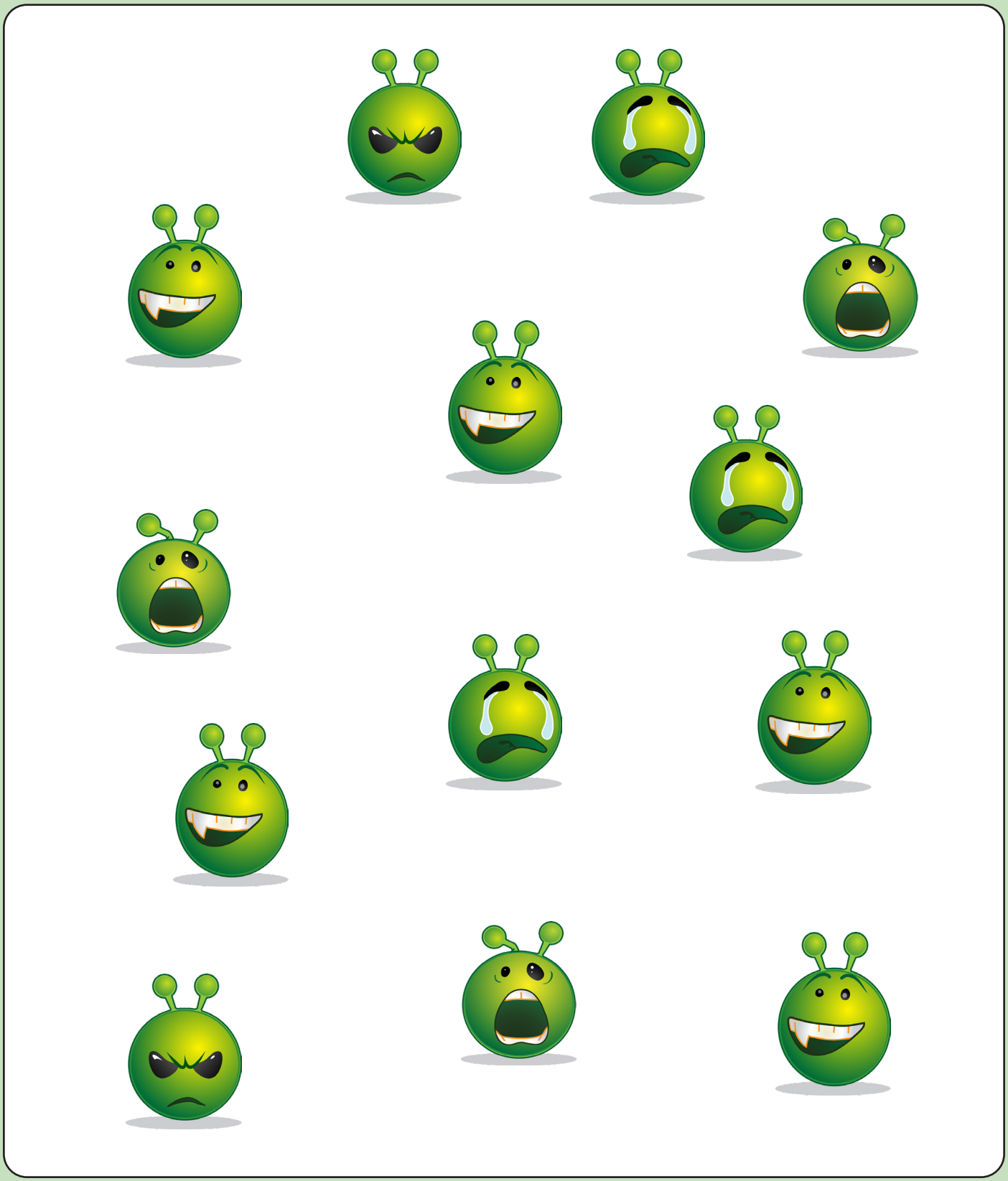

POST 5

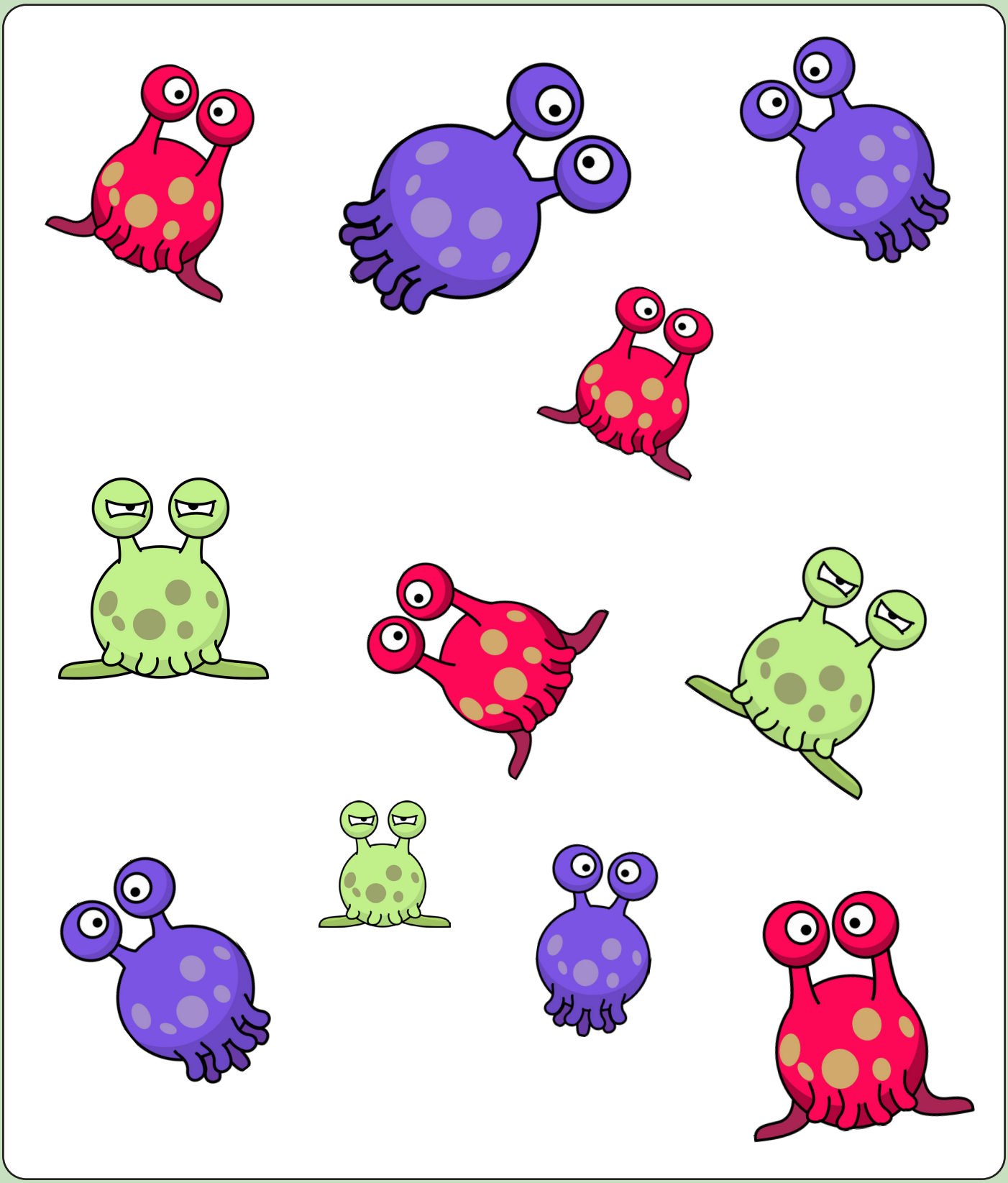

POST 6

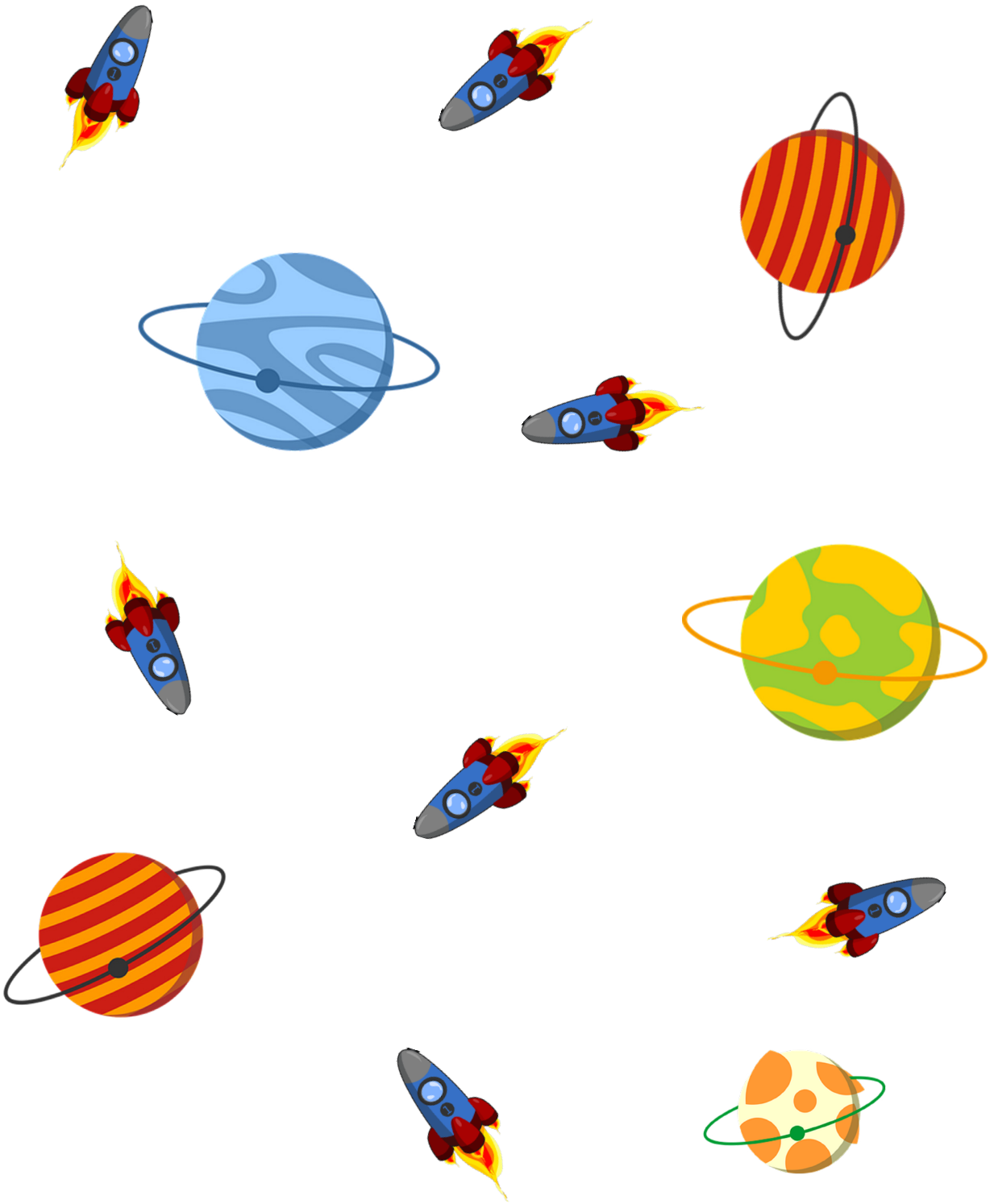

POST 7

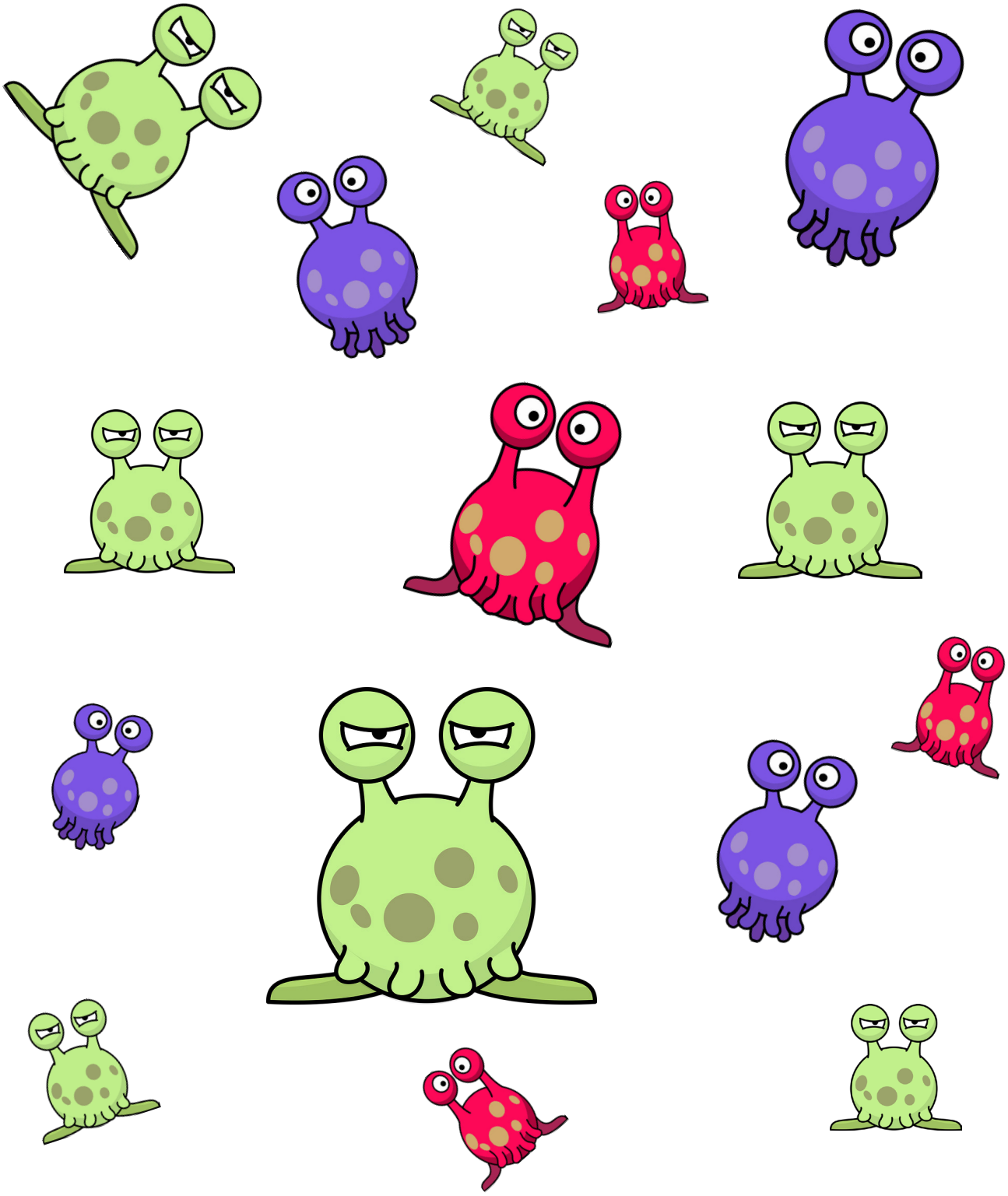

POST 8

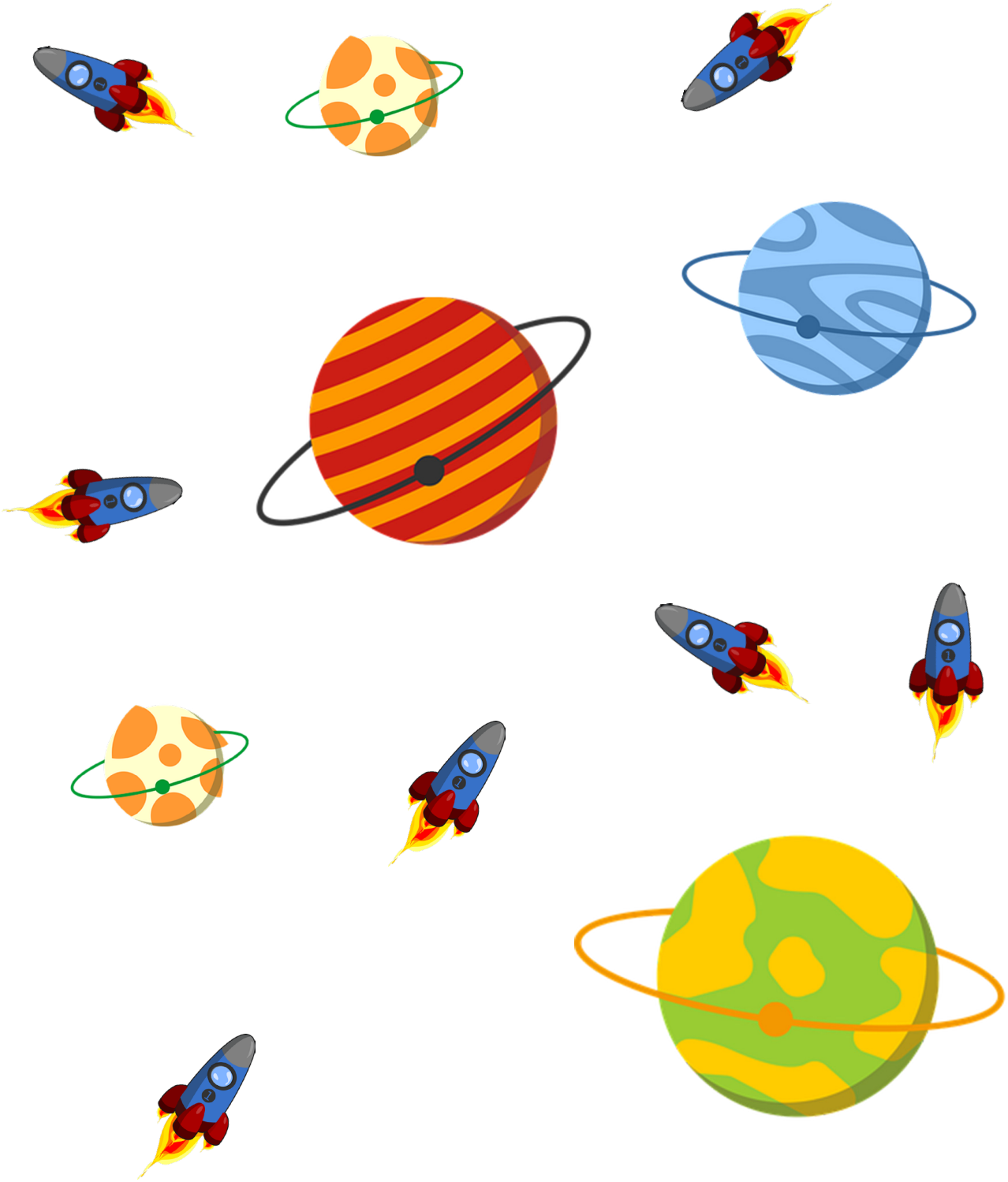

POST 9

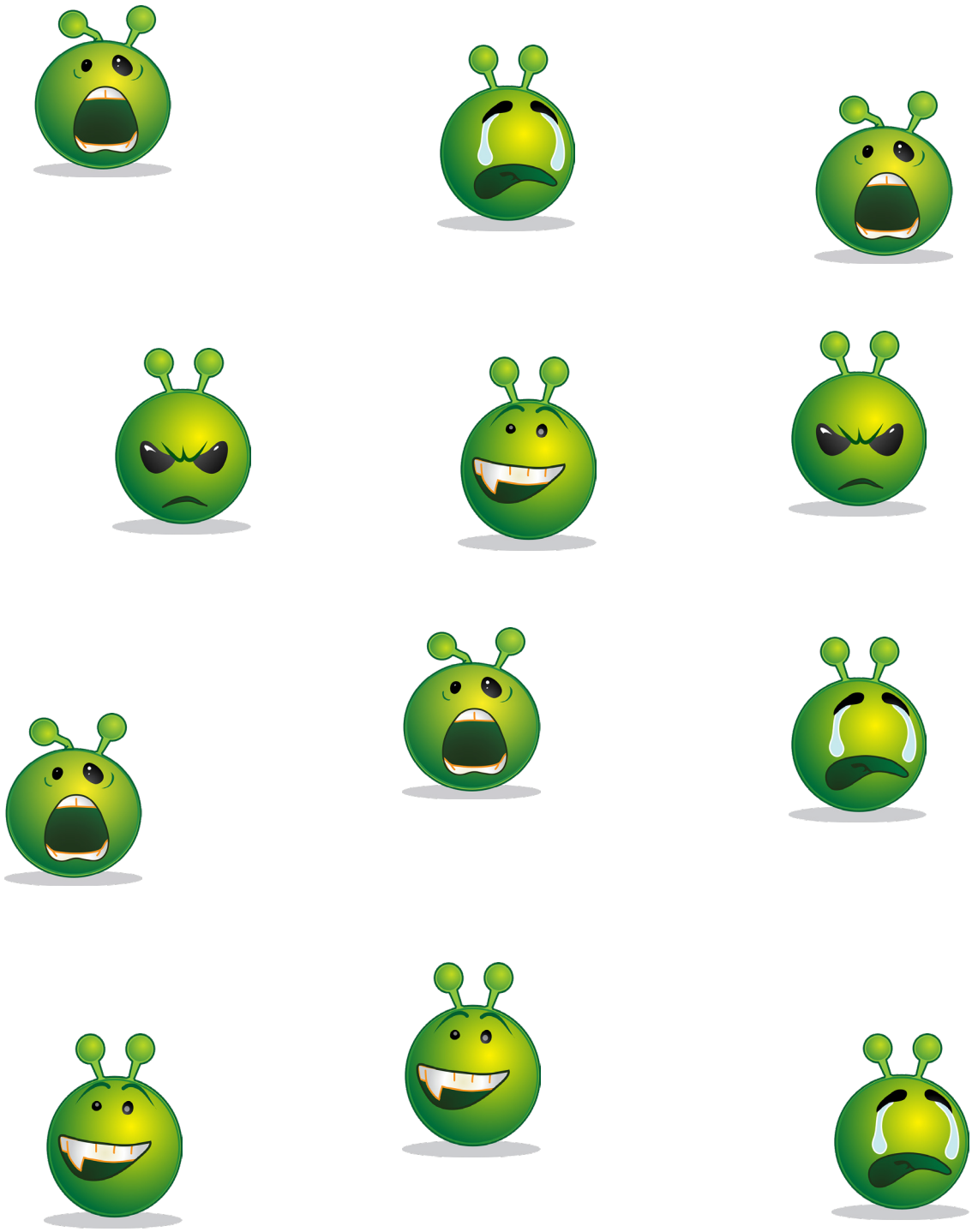

POST 10

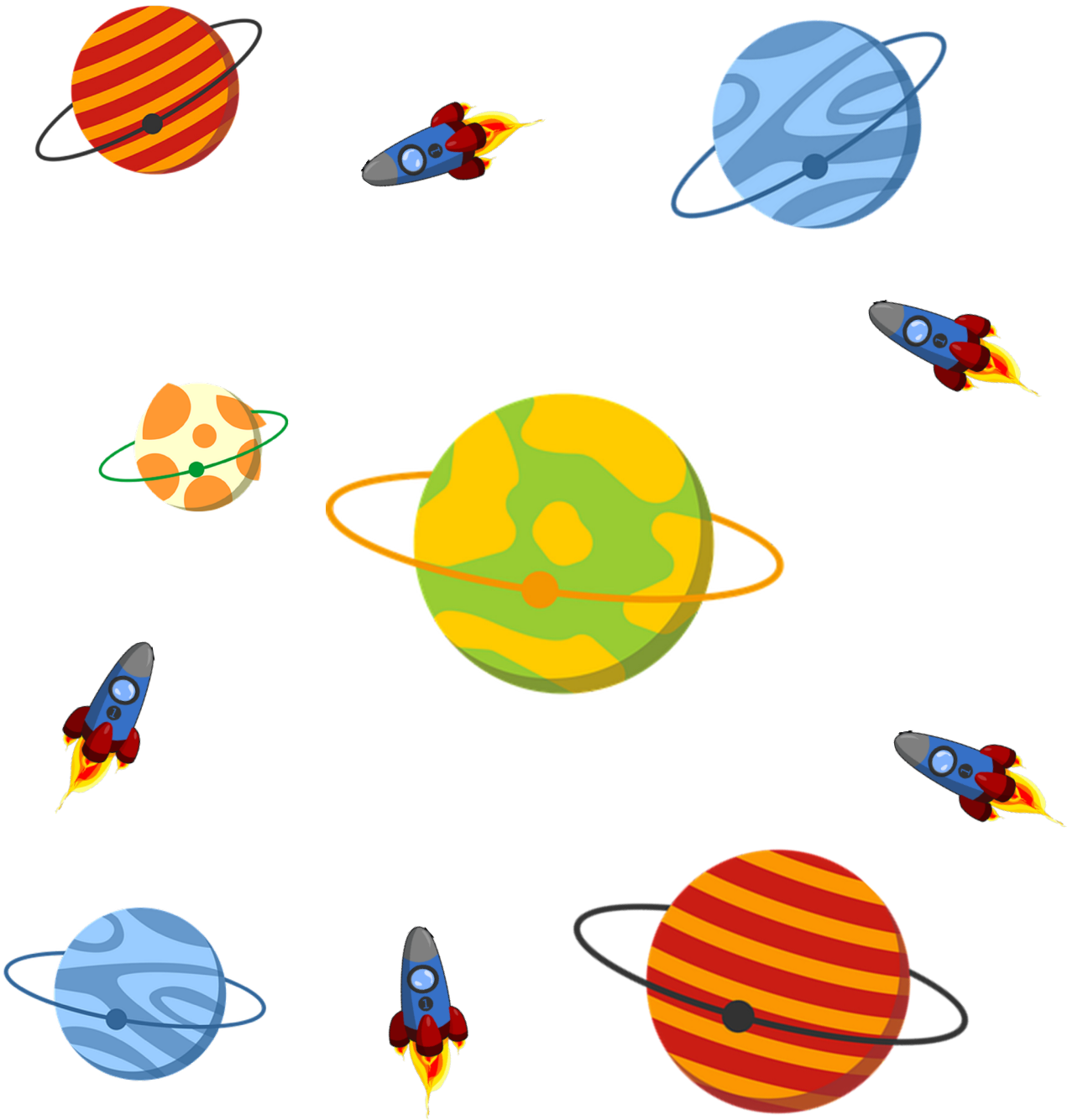

POST 11

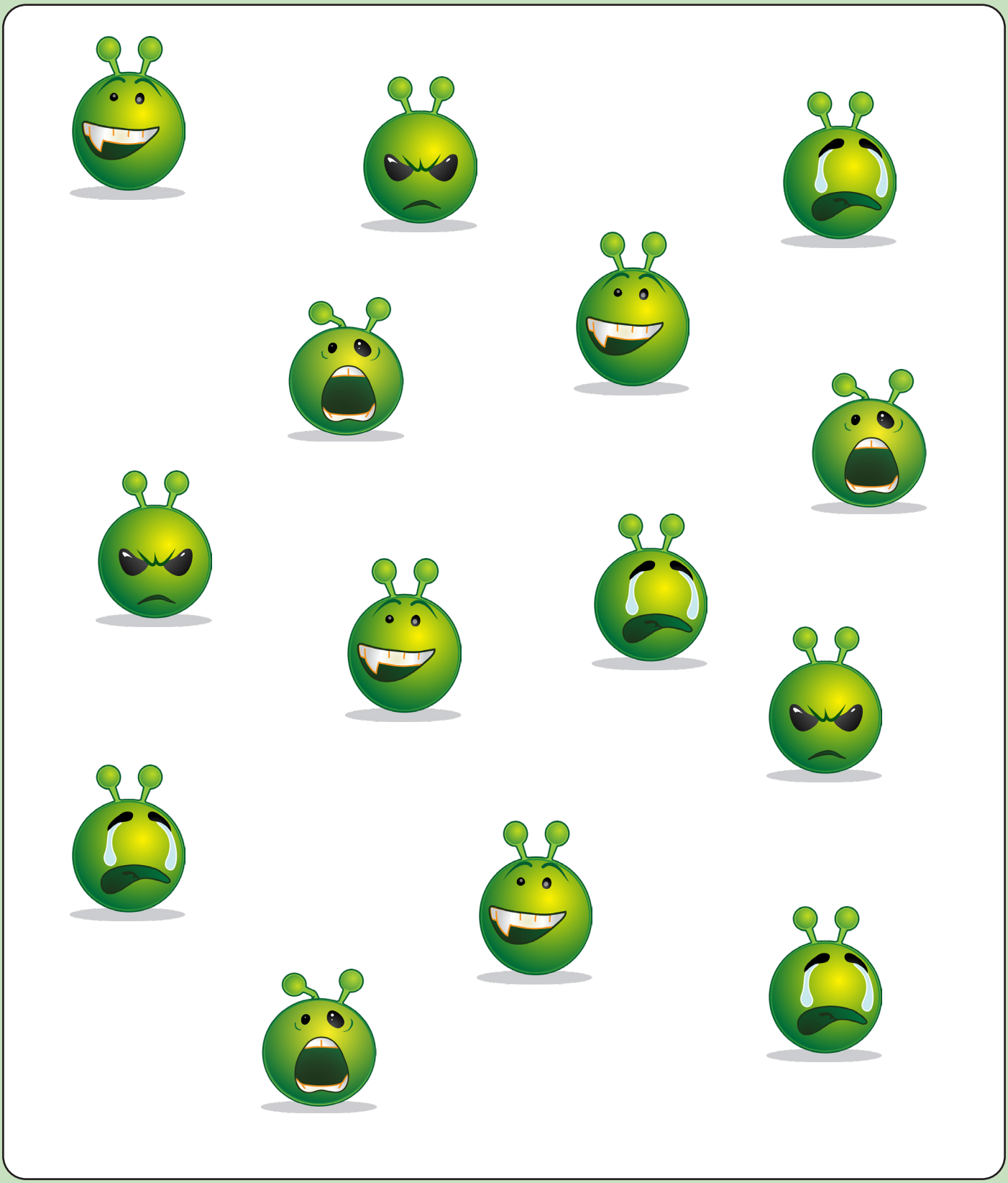

POST 12

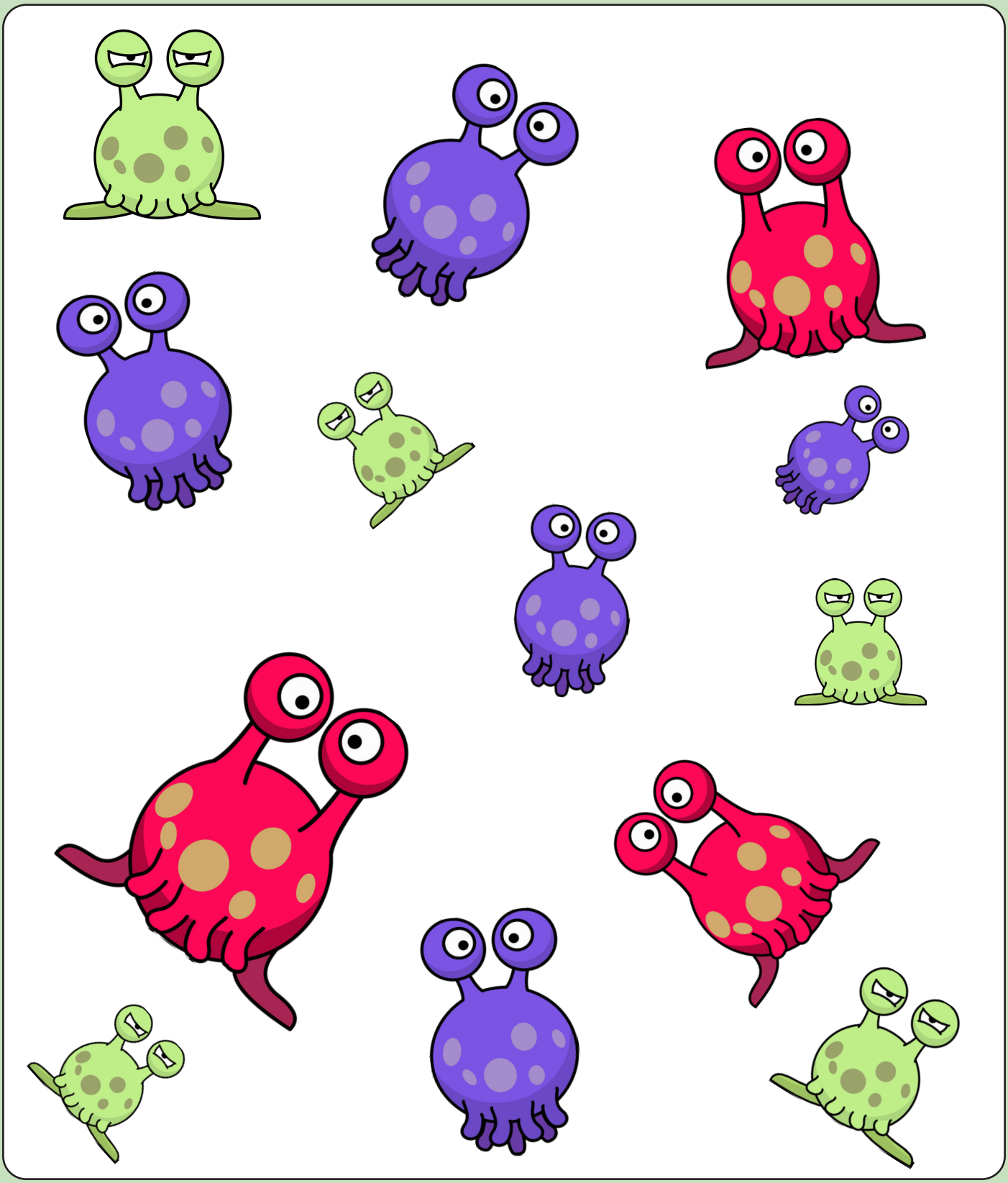